# 2nd Grade

## Common Core Aligned

# Morning Work

# 3RD QUARTER

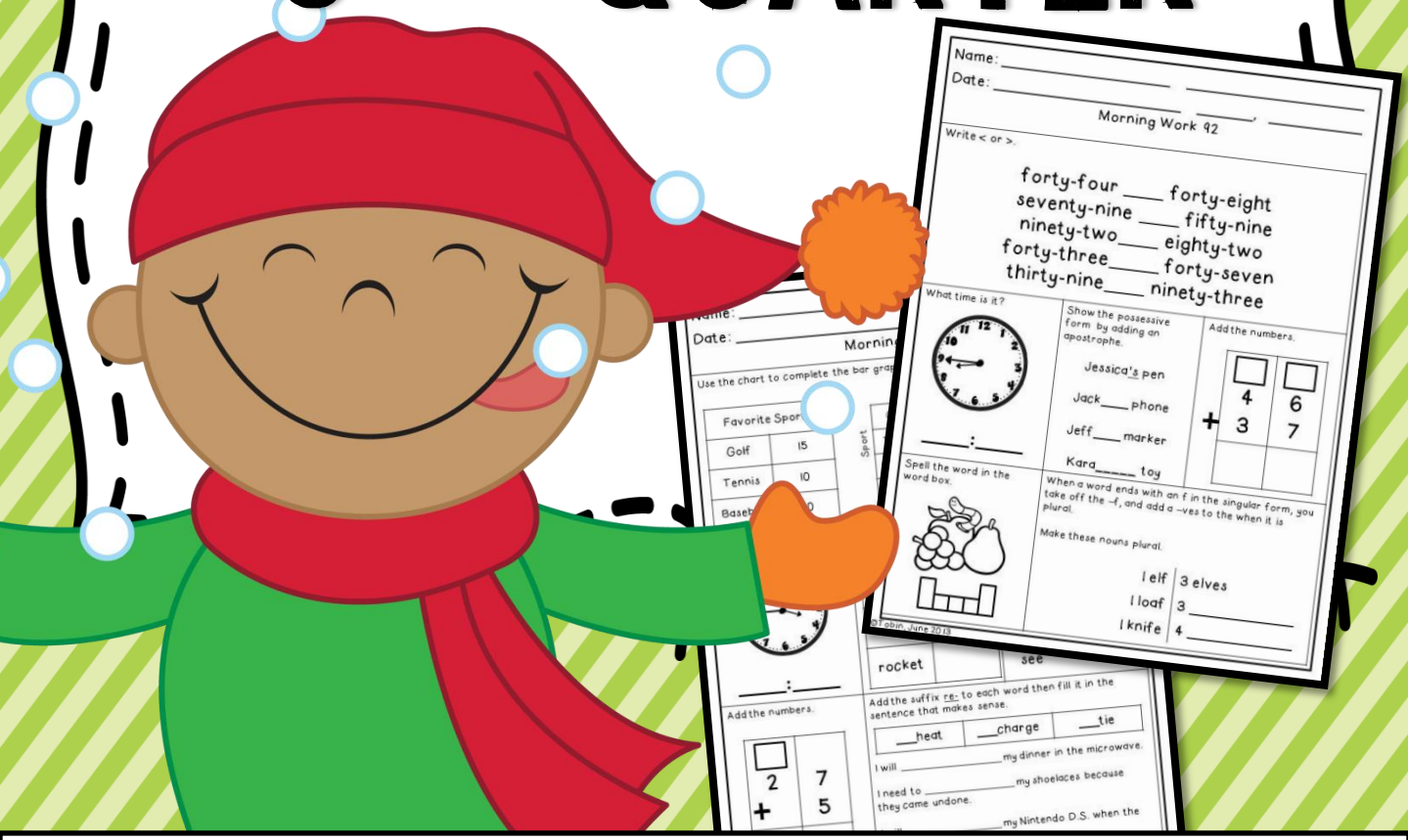


**Created by Jessica Tobin**

# Skills:

MATH-

- Telling time to the quarter
- Adding 2-digit numbers
- Regrouping
- Fact families
- Reading a graph
- Arrays
- Mental Math
- Adding 3 digit numbers
- Adding quarters and pennies
- Repeated addition
- Number words
- Comparing numbers
- Adding/Subtracting decades
- Expanded Notation
- 100 more/less
- Place Value to 1,000
- Shading/drawing fractions
- Number Order
- a.m. versus p.m.

ELA-

- Reading Comprehension
- Writing sentences
- Fixing incorrect sentences
- Irregular past tense verbs
- Vocabulary
- Possessive nouns
- Long vowel words
- Vowel teams
- Irregular plural nouns
- Quotation Marks
- Rhyming Words
- Prefixes and Suffixes
- Reflexive Pronoun
- Identifying adverbs
- Adjectives, nouns, verbs
- Contractions
- Multiple meaning words
- Abbreviations
- Homophones
- ABC Order
- Vowel teams

Name: _____ _____

Date: _____ _____, _____

# Morning Work 91

Write two sentences about the new year.

_____

_____

_____

_____

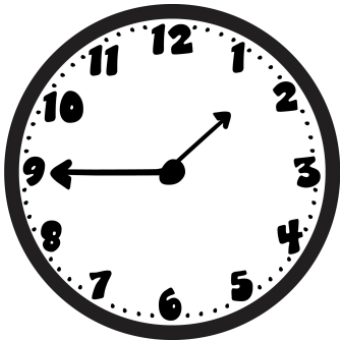

What time is it?

_____:_____

Match the verb to its irregular past tense verb.

| | |
|---|---|
| run | got |
| get | swam |
| swim | ran |
| find | found |

Add the numbers.

| | |
|---|---|
| □ 3 + | 8 7 |
| | |

Draw an array for the repeated addition problem.

2+2+2=6

irregular (adj)- not following usual rules or procedures; not normal or regular

Use <u>irregular</u> in a sentence.

_____

_____

_____

©Tobin, June 2013

Name: _____ _____

Date: _____ _____, _____

# Morning Work 92

Write < or >.

forty-four ____ forty-eight

seventy-nine ____ fifty-nine

ninety-two____ eighty-two

forty-three_____ forty-seven

thirty-nine____ ninety-three

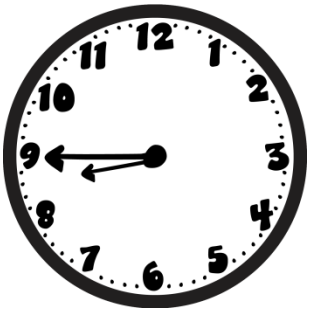

What time is it?

_____:_____

Show the possessive form by adding an apostrophe.

Jessica's pen

Jack____ phone

Jeff____ marker

Kara_____ toy

Add the numbers.

| | | |
|---|---|---|
| | 4 | 6 |
| + | 3 | 7 |
| | | |

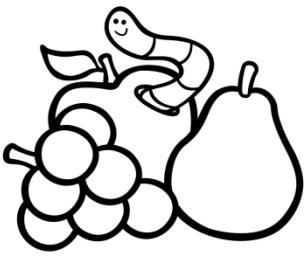

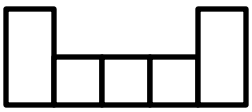

Spell the word in the word box.

When a word ends with an f in the singular form, you take off the –f, and add –ves to the word when it is plural.

Make these nouns plural.

| | |
|---|---|
| 1 elf | 3 elves |
| 1 loaf | 3 _____ |
| 1 knife | 4 _____ |

©Tobin, June 2013

Name: _____ _____

Date: _____ _____, _____

# Morning Work 93

Solve the math problems.

| | | | | |
|---|---|---|---|---|
| 45 | 67 | 33 | 28 | 52 |
| +30 | +20 | +60 | +10 | +40 |

Write the expanded form.

495

_____ + _____ + _____ = _____

Write the irregular plural noun.

1 child 3 _____

1 goose 2 _____

Fix the sentences.

i wint to thu stor. i bought grapes apples an bananas

Draw the hands on the clock.

7:45

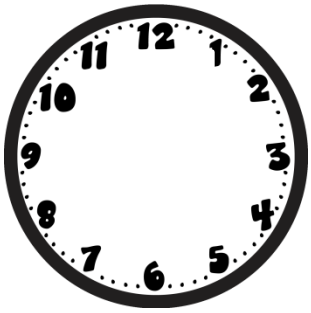


Fill in the missing quotes.

My mom said, Come inside and eat your dinner.

©Tobin, June 2013

Name: _____ _____

Date: _____ _____, _____

Morning Work 94

# Polar Bears

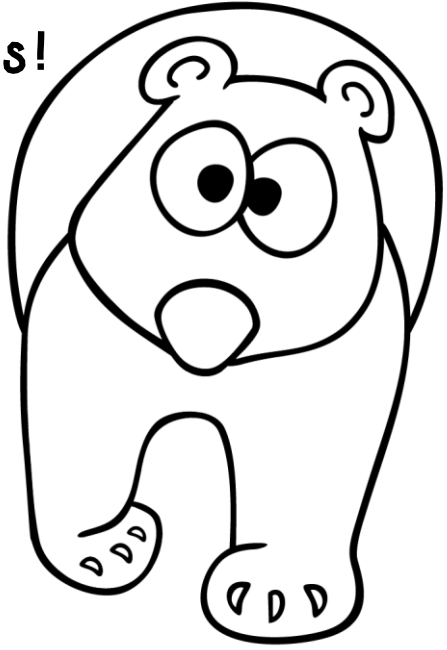

The polar bear is an arctic animal that lives in very cold weather. They eat mostly seal for their main diet and stand on ice to hunt seals in the water. A polar bear can weigh over 1,000 pounds! It can also grow over ten feet long. Since a lot of the ice is melted in the world, polar bears are not living as long as they used to. Without the ice, they can't hunt for seals.

Why are polar bears dying?

_____

_____

_____

How big can a polar bear get?

_____

What type of food do polar bears eat?

- ◯ A. Fish
- ◯ B. Krill
- ◯ C. Seals
- ◯ D. Plants

©Tobin, June 2013

Name: _____ _____

Date: _____ _____, _____

# Morning Work 95

Use the chart to complete the bar graph.

| Favorite Sports | |
|---|---|
| Golf | 15 |
| Tennis | 10 |
| Baseball | 20 |

| Sport | | | | |
|---|---|---|---|---|
| Golf | | | | |
| Tennis | | | | |
| Baseball | | | | |
| | 5 | 10 | 15 | 20 |

Number of People

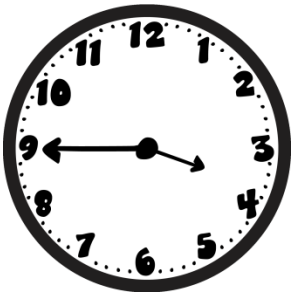

What time is it?

_____:_____

Write a rhyming word next to the given word.

| | |
|---|---|
| candle | |
| plug | |
| rocket | |

Match the verb to its irregular past tense.

| | |
|---|---|
| wear | paid |
| pay | saw |
| bite | wore |
| see | bit |

Add the numbers.

| | |
|---|---|
| □<br>2<br>+ | 7<br>5 |
| | |

Add the prefix re- to each word then fill it in the sentence that makes sense.

| | | |
|---|---|---|
| ___heat | ___charge | ___tie |

I will _____ my dinner in the microwave.

I need to _____ my shoelaces because they came undone.

I will _____ my Nintendo D.S. when the batteries die.

©Tobin, June 2013

Name: _____ _____

Date: _____ _____, _____

# Morning Work 96

Write the numbers that are <u>100 more</u> than the number given.

| | |
|---|---|
| 567 | |
| 352 | |
| 226 | |
| 104 | |

My dad told me to take the garbage out myself.

What is the reflexive pronoun in the sentence?

_____

What is the subject it is referring to?_____

Circle the adverb in each sentence.

She walked slowly to the store.

I answered the question quickly.

She watched T.V. quietly.

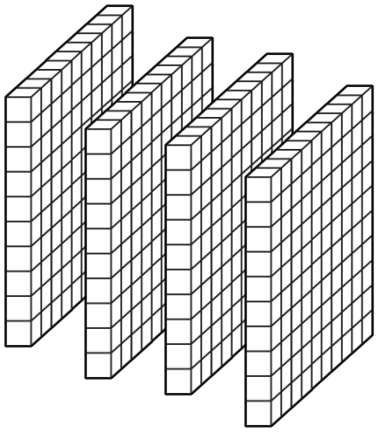

How many blocks are there?

_____

intelligence (n)- the ability to learn or understand new information or situations

Use <u>intelligence</u> in a sentence.

_____

_____

_____

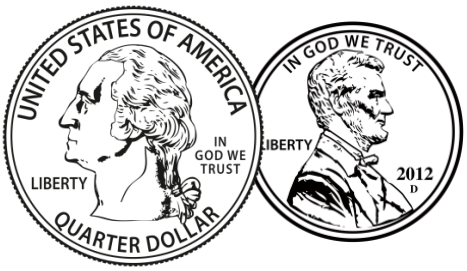

How much money do you have?

_____ ¢

©Tobin, June 2013

Name: _____ _____

Date: _____ _____, _____

# Morning Work 97

Write two sentences about winter.

_____

_____

_____

_____

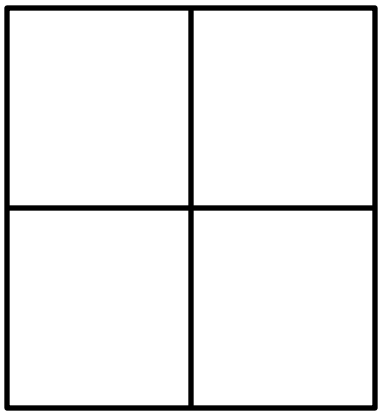

Color 3 out of 4.

Write 5 adjectives for snow.

_____

_____

_____

_____

_____

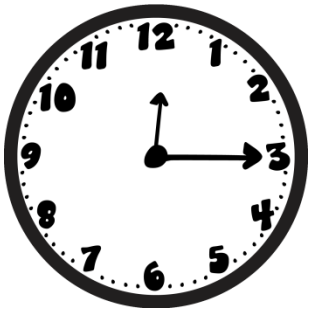

What time is it?

_____:_____

Circle the adverb in each sentence.

She wrote neatly.

He snored loudly.

I read a book every day.

Write the repeated addition sentence for the array.

O O O O O O O O O

O O O O O O O O O

O O O O O O O O O

_____ + _____ + _____ = _____

©Tobin, June 2013

Name: _____ _____

Date: _____ _____, _____

# Morning Work 98

Show the possessive form using an apostrophe.

Mom____ money

Dad____ car

Daniel____ book

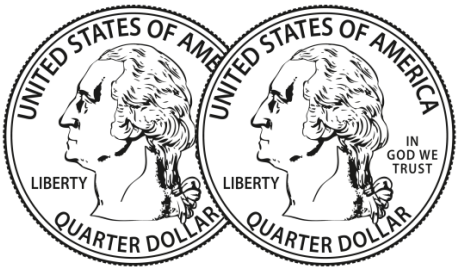

How much money do you have?

_____ ¢

Fill in the missing quotes.

My teacher said, Sit down or we will lose our recess.

How are you? asked my sister.

Write the expanded form.

337

_____ + ____ + ____ = _____

Draw the hands on the clock.

11:15

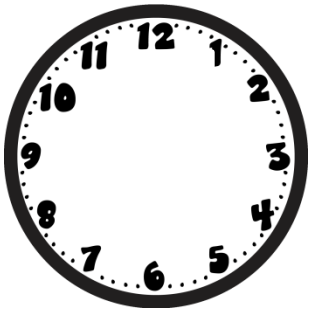


My teacher talked to herself while she was sitting at her desk.

What is the reflexive pronoun in the sentence? _____

What is the subject it is referring to?

_____

©Tobin, June 2013

Name: _____ _____

Date: _____ _____, _____

# Morning Work 99

Solve the math problems.

| | | | | |
|---|---|---|---|---|
| 47 | 29 | 85 | 63 | 80 |
| -10 | -20 | -30 | -40 | -50 |

Write the irregular plural nouns.

| 1 mouse |
|---|
| 3 _____ |

| 1 foot |
|---|
| 2 _____ |

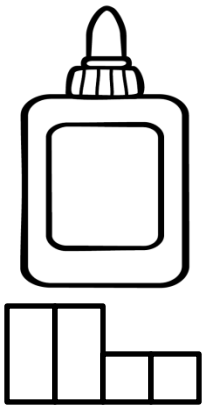

Spell the long u word in the word box.

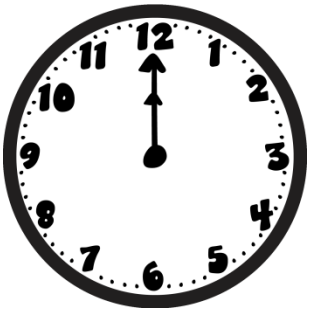

What time is it?

_____:_____

Add the numbers.

| | |
|---|---|
| □ 1 + | 4 7 |
| | |

Add the suffix –er to each word, then put the new word into the correct sentence.

| | | |
|---|---|---|
| teach___ | preach___ | sing___ |

I heard the _____ on the radio.

My _____ told us a message at church.

My _____ gave us math and reading homework.

©Tobin, June 2013

Name: _____ _____

Date: _____ _____, _____

# Morning Work 100

Fix the sentences.

I wunt to go to tha prk and plae soccer baseball and basketball

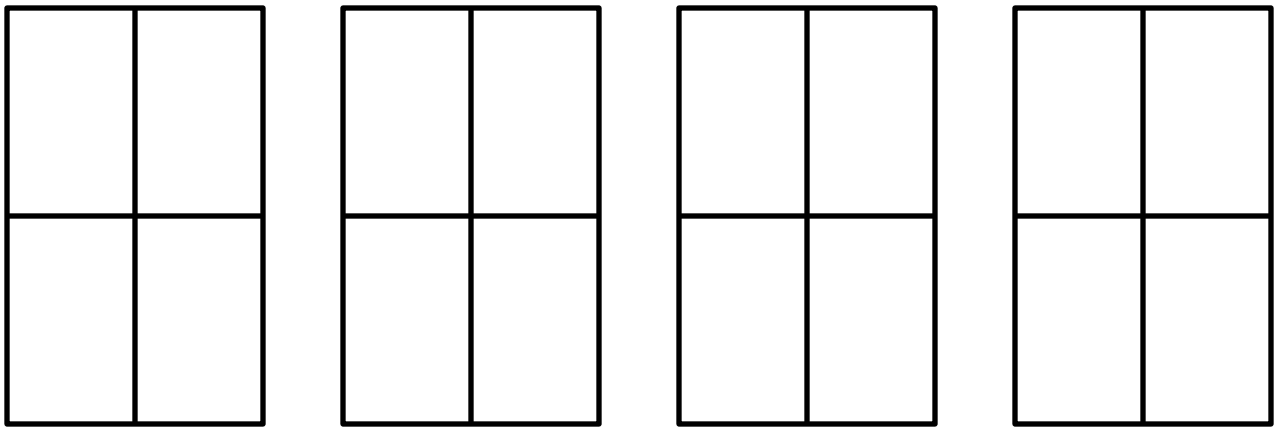

Show four different ways to color 2 out of 4.

Write four facts for the numbers.

**18, 5, 13**

_____ + _____ = _____

_____ + _____ = _____

_____ - _____ = _____

_____ - _____ = _____

gigantic (adj)- of great size; huge or enormous

Use gigantic in a sentence.

_____

_____

_____

©Tobin, June 2013

Name: _____ _____

Date: _____ _____, _____

# Morning Work 101

Solve the math problems.

| | | |
|---|---|---|
| 15 | 17 | 18 |
| + 5 | + 5 | + 6 |

Fill in the irregular past tense verb.

I will <u>see</u> you at the store.

I _____ you at the store.

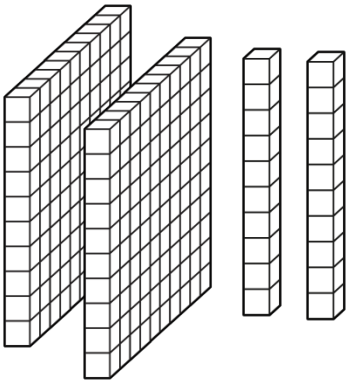

How many blocks are there?

_____

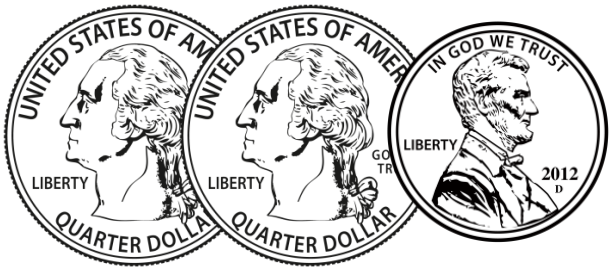

How much money do you have?

_____ ¢

Match the verb to its irregular past tense.

| | |
|---|---|
| win | tore |
| sink | woke |
| tear | sank |
| wake | won |

Add an apostrophe to show the possessive form.

Nick____ house

Zack____ computer

Joe____ mouse

©Tobin, June 2013

Name: _____ _____

Date: _____ _____, _____

# Morning Work 102

Use the chart to complete the graph.

| Favorite Colors | |
|---|---|
| Red | 5 |
| Yellow | 3 |
| Pink | 7 |

| Color | | | | | | | |
|---|---|---|---|---|---|---|---|
| Red | | | | | | | |
| Yellow | | | | | | | |
| Pink | | | | | | | |
| | 1 | 2 | 3 | 4 | 5 | 6 | 7 |

Number of People

Write the contractions.

can not

_____

could not

_____

Add the numbers.

| | |
|---|---|
| □ 4 + 2 | 5 6 |
| | |

Write a rhyming word next to the given word.

| | |
|---|---|
| berry | |
| clover | |
| other | |

Solve these near doubles facts.

8+9= _____

9+10= _____

11+12= _____

7+8= _____

Add the prefix un- to each word, then fill the words into the sentences.

| | | |
|---|---|---|
| ___safe | ___plug | ___able |

Save electricity and _____ the TV when you aren't watching it.

It is _____ to walk at night by yourself.

I was _____ to think of my answer, so I didn't write anything down.

©Tobin, June 2013

Name: _____ _____

Date: _____ _____, _____

# Morning Work 103

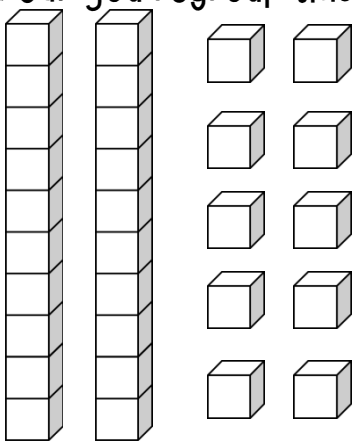

How can you regroup this set of cubes?

2 tens and 10 ones

=

Draw the hands on the clock.

10:30

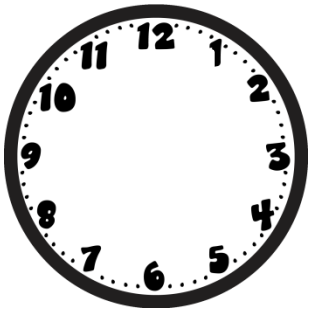


Fill in the missing quotes.

James said, Ow, that is hot!

Ashley said, There is a bee! Watch out!

Choose the correct definition for the multiple meaning word.

I can't wait to go on a <u>trip</u> to Florida.

- ○ trip (v)- to fall over
- ○ trip (n)- a journey, such as a vacation

Write four facts for the numbers.

| 16, 9, 7 |
|---|

_____ + _____ = _____

_____ + _____ = _____

_____ - _____ = _____

_____ - _____ = _____

©Tobin, June 2013

Name: _____ _____

Date: _____ _____, _____

Morning Work 104

# Building a Snowman

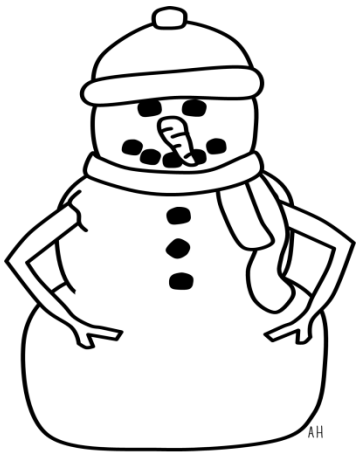

There are a few steps for building a snowman. First, you start with building the body. You need three snowballs, one small, one medium, and one big. Once you roll three big snowballs, you will stack them on top of each other. After you build the body, you can start to add the body parts. Give it sticks for arms and coal for eyes. Don't forget the carrot for the nose. Finally, you add your hats, scarves, and mittens.

What is the last step to building a snowman?

_____

_____

How many body parts does your snowman need?

_____

This reading passage explains...

- ◯ A. Who invented the snowman
- ◯ B. How to build a snowman
- ◯ C. Why its fun to build a snowman
- ◯ D. A story about a snowman

©Tobin, June 2013

Name: _____ _____

Date: _____ _____, _____

# Morning Work 105

Write two sentences about how the weather feels outside.

_____

_____

_____

_____

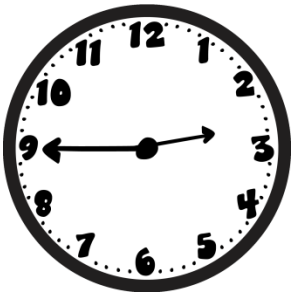

What time is it?

_____:_____

Add the numbers

| | |
|---|---|
| □ | |
| 6 | 4 |
| + 2 | 5 |
| | |

Circle the adverb in each sentence.

I clicked the computer mouse twice.

She happily sang a song

I silently sat in time out.

She bought the ice cream cone all by herself.

What is the reflexive pronoun in the sentence?

_____

What is the subject it is referring to?

_____

Solve the math problems.

| | | |
|---|---|---|
| 27 | 24 | 35 |
| + 11 | +21 | +22 |

©Tobin, June 2013

Name: _____ _____

Date: _____ _____, _____

# Morning Work 106

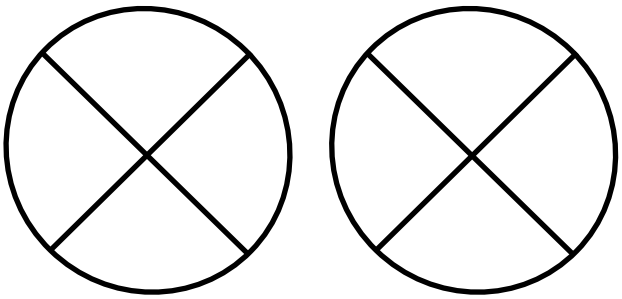

Color 3 out of the 4 parts.

Write the number word next to the number.

| | |
|---|---|
| 75 | |
| 39 | |
| 52 | |

Write the numbers that are <u>100 more</u> than the number given.

| | |
|---|---|
| 785 | |
| 154 | |
| 805 | |
| 457 | |

weep (v)- to cry softly

Use weep in a sentence.

_____

_____

_____

Write the irregular plural nouns.

1 man 3 _____

1 woman 2 _____

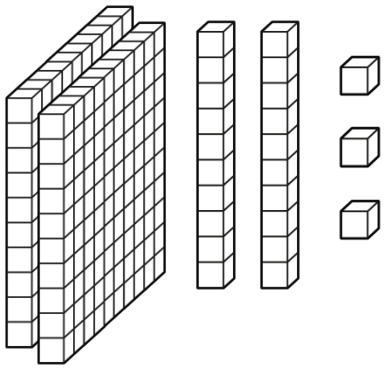

How many blocks are there?

_____

©Tobin, June 2013

Name: _____ _____

Date: _____ _____, _____

# Morning Work 107

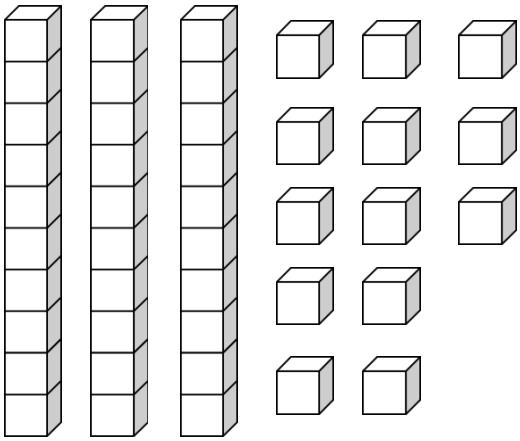

How can you regroup this set of cubes?

3 tens and 13 ones

=

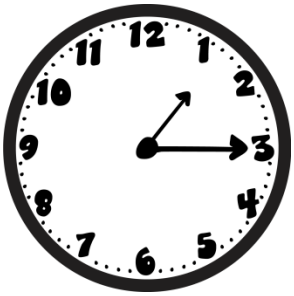

What time is it?

_____:_____

Write the suffix –less on each word, then put the new words in the correct sentence.

| | | |
|---|---|---|
| hair___ | taste___ | wire___ |

Water is _____ because it doesn't have a taste or smell.

My uncle is _____ because he is bald.

My mom's phone is _____ because it doesn't have a cord.

Write rhyming words next to the given words.

| | |
|---|---|
| June | |
| they | |
| poor | |

Write < or >.

fifty-five ____ fifty-six

seventy-nine ____ forty-nine

ninety-six ____ eighty-six

thirty-two ____ thirty-six

forty-nine ____ fifty-nine

©Tobin, June 2013

Name: _____ _____

Date: _____ _____, _____

# Morning Work 108

Add the prefix pre- to each word and fill the words into the sentence.

| | |
|---|---|
| ___school | ___view |

I saw the _____ of *The Smurfs* before the movie came on.

My sister goes to _____ because she isn't old enough for Kindergarten.

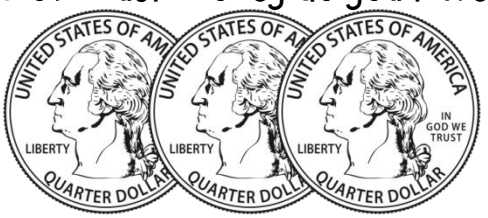

How much money do you have?

_____ ¢

Fill in the irregular past tense verb.

She will do her homework after school.

She _____ her homework after school.

Solve the math problems.

| | | | | |
|---|---|---|---|---|
| 87 | 55 | 80 | 95 | 74 |
| -10 | -20 | -30 | -40 | -50 |

Write four verbs you can do in the water.

_____

_____

_____

_____

Complete the part-part whole mat. Show your work on the side.

| | |
|---|---|
| 27 | |
| | 15 |

_____

©Tobin, June 2013

Name: _____ _____

Date: _____ _____, _____

# Morning Work 109

Write the expanded form.

799

_____ + _____ + _____ = _____

Circle the two sentences where the multiple meaning word means the same thing.

My brother acted in a play.

I like to play at recess.

They sang in the school play.

visible (adj)- able to be seen by someone or something else

Use visible in a sentence.

_____

_____

_____

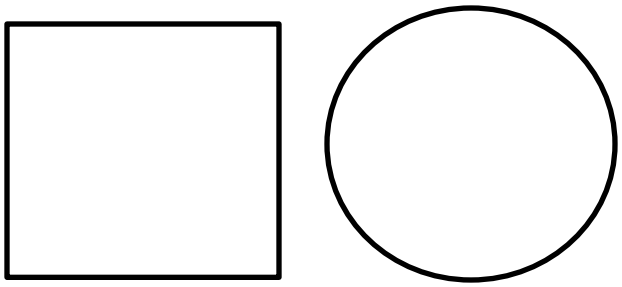

Split these shapes into 3 equal pieces.

Fill in the missing quotations.

I can bounce a ball, said Justin.

I will call my mom, said Chris.

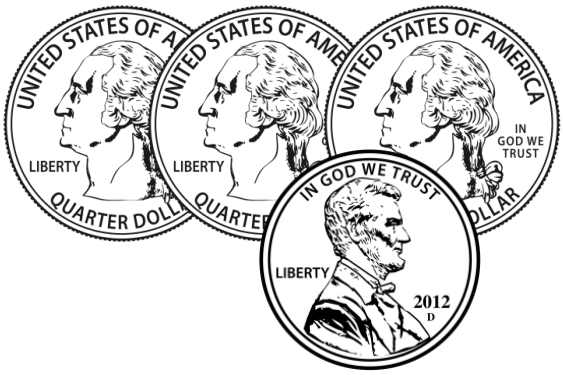

How much money do you have?

_____¢

©Tobin, June 2013

Name: _____ _____

Date: _____ _____, _____

# Morning Work 110

Write two sentences about what you've learned this year so far.

_____

_____

_____

_____

Add the numbers.

| | |
|---|---|
| 3<br>+ 2 | 9<br>9 |
| | |

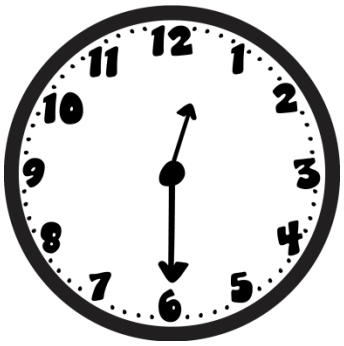

What time is it?

_____:_____

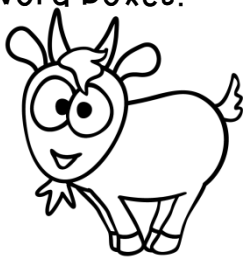

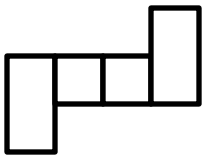

Spell the long o word in the word boxes.

Circle the adverb in each sentence.

I never play in the mud.

I ran away.

I sadly cleaned my room.

Write the repeated addition sentence for the array.

o o o o o o o

o o o o o o o

o o o o o o o

_____ + _____ + _____ = _____

©Tobin, June 2013

Name: _____ _____

Date: _____ _____, _____

# Morning Work III

Write four facts for the numbers.

**20, 6, 14**

_____ + _____ = _____

_____ + _____ = _____

_____ - _____ = _____

_____ - _____ = _____

Choose the correct definition for the multiple meaning word.

I picked up the feather and it was <u>light</u>.

○ light (adj)- not heavy in weight

○ light (n)- something you turn on to see

Show the possessive form using an apostrophe.

Mitch____ plate

Arthur____ coffee

Ashley____ cup

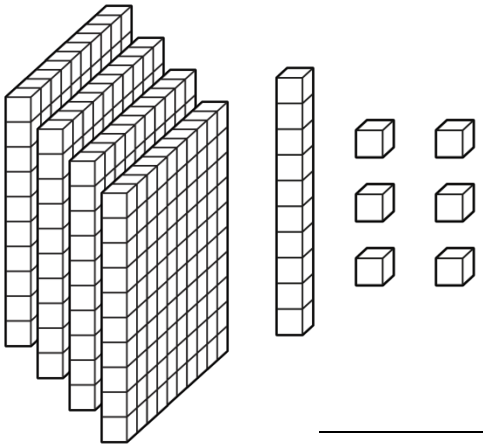

How many blocks are there?

_____

Draw the hands on the clock.

12:45

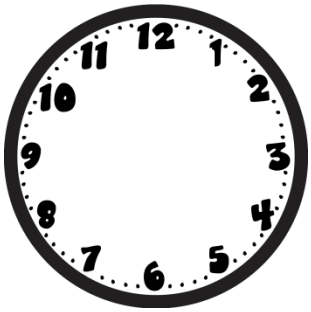


Grandma told my brother and me to make our sandwiches by ourselves.

What is the reflexive pronoun in the sentence? _____

What is the subject it is referring to? _____

©Tobin, June 2013

Name: _____ _____

Date: _____ _____, _____

# Morning Work 112

Fix the sentence.

i can reed rite and spel. it makes me proud uv miself

_____

_____

_____

_____

_____

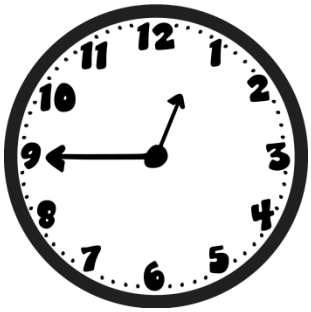

What time is it?

_____:_____

Subtract the numbers.

| | | |
|---|---|---|
| | 4 | 6 |
| - | 2 | 5 |
| | | |

Write the contractions.

should have

_____

should not

_____

Write the irregular plural nouns.

| 1 tooth |
|---|
| 8 _____ |

| 1 person |
|---|
| 9 _____ |

Complete the part-part-whole mat. Show your work.

| 30 | |
|---|---|
| | 18 |

_____

©Tobin, June 2013

Name: _____ _____

Date: _____ _____, _____

Morning Work 113

# My Favorite Valentine

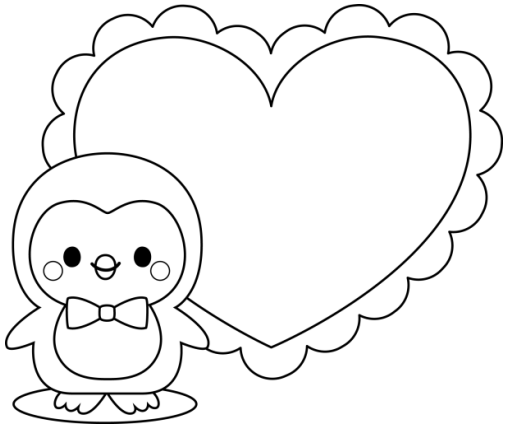

My classroom did a big Valentine exchange this year on Valentine's Day. Every student had to make or buy a Valentine for all the students in the classroom. We could also bring in treats if we wanted. We passed our treats out, then spent five minutes looking through our Valentine's boxes. While I ate a chocolate cupcake, I found an awesome card from Jenny. It was the cutest kitten Valentine.

What was her favorite Valentine's card?

_____

What did the students do first at the party?

_____

Who do you think is telling this story?

- ◯ A. The teacher
- ◯ B. A student
- ◯ C. A parent
- ◯ D. The principal

©Tobin, June 2013

Name: _____ _____

Date: _____ _____, _____

# Morning Work 114

Write two sentences about what you like to eat for lunch.

_____

_____

_____

_____

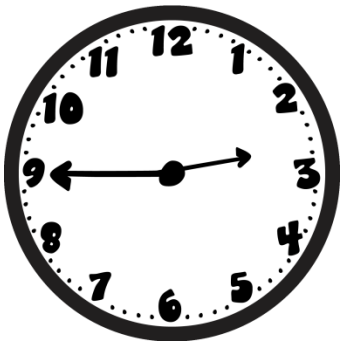

What time is it?

_____:_____

Write rhyming words next to the given words.

| | |
|---|---|
| mummy | |
| time | |
| nosey | |

Subtract the numbers.

| | | |
|---|---|---|
| | 3 | 9 |
| - | 1 | 5 |
| | | |

Circle the correct homophone that belongs in this sentence.

I saw a crab ____ the ocean.

by buy

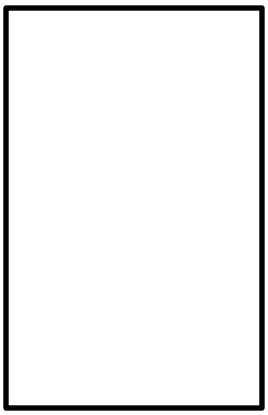

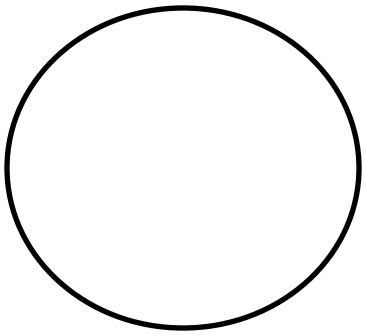

Split these shapes into two equal pieces.

©Tobin, June 2013

Name: _____ _____

Date: _____ _____, _____

# Morning Work 115

Write the number word next to the number.

| | |
|---|---|
| 41 | |
| 73 | |
| 26 | |

Write the expanded form.

592

_____ + _____ + _____ = _____

Write the numbers that are <u>100 less</u> than the number given.

| | |
|---|---|
| 585 | |
| 632 | |
| 295 | |
| 378 | |

balanced (adj)- to be even or equal on both sides

Use <u>balanced</u> in a sentence.

_____

_____

_____

Write four facts for the numbers.

7, 6, 13

_____ + _____ = _____

_____ + _____ = _____

_____ - _____ = _____

_____ - _____ = _____

Write the abbreviation next to each word.

Misses _____

Mister _____

January _____

Tuesday _____

©Tobin, June 2013

Name: _____ _____

Date: _____ _____, _____

# Morning Work 116

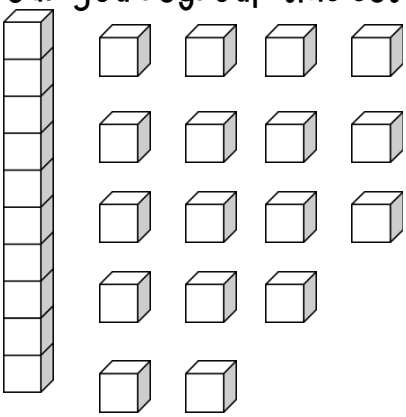

How can you regroup this set of cubes?

1 tens and 17 ones

=

Write five verbs you can do in the winter.

_____

_____

_____

_____

_____

Circle the two sentences where the multiple meaning word means the same thing.

I can jump very high.

She can write her name in cursive.

I have a can of vegetables.

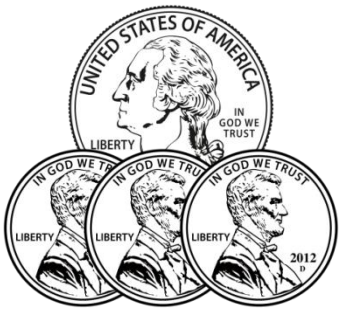

How much money do you have?

_____ ¢

Draw an array for the repeated addition problem.

5+5+5= 15

©Tobin, June 2013

Name: _____ _____

Date: _____ _____, _____

# Morning Work 117

Fix the sentence.

i am hungry. wut iz for dinner

Fill in the prefix mis- to the beginning of each word, then fill the new words into the sentences.

| | | |
|---|---|---|
| ___match | ___take | ___spell |

I made a _____ on the test and got an answer wrong.

I might _____ a word on my spelling test if I don't study.

When I do my laundry, I always _____ my socks.

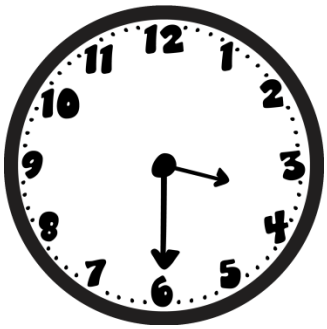

What time is it?

_____:_____

Subtract the numbers.

| | | | | | | | |
|---|---|---|---|---|---|---|---|
| | ☐ | ☐ | | | ☐ | ☐ |
| | 5 | 3 | | | 4 | 2 |
| - | 1 | 7 | | - | 2 | 6 |
| | | | | | | |

©Tobin, June 2013

Name: _____ _____

Date: _____ _____, _____

# Morning Work 118

Write two sentences about what you would do with $100.

_____

_____

_____

_____

Round each number to the nearest ten.

13 _____

77 _____

62 _____

85 _____

Circle the adverb in each sentence.

He ran swiftly.

I nervously walked down the hallway.

I gently held the newborn baby.

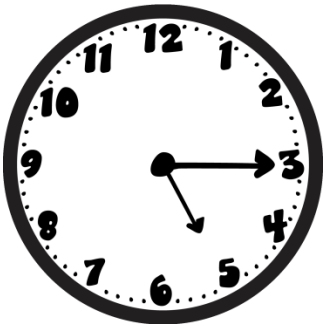

What time is it?

_____:_____

Fill in the missing quotation marks.

That acorn fell from the tree, said my dad.

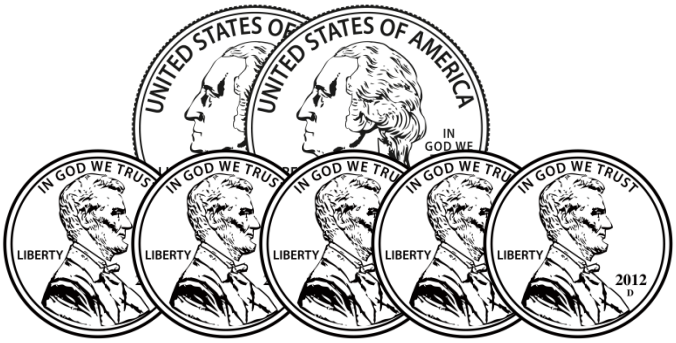

How much money do you have?

_____ ¢

©Tobin, June 2013

Name: _____ _____

Date: _____ _____, _____

# Morning Work 119

Use the chart to complete the graph.

| Favorite Day | |
|---|---|
| Saturday | 20 |
| Sunday | 5 |
| Friday | 15 |

| Day of the Week | | | | |
|---|---|---|---|---|
| Sat. | | | | |
| Sun. | | | | |
| Fri. | | | | |
| | 5 | 10 | 15 | 20 |

Number of People

Solve the math problem.

| | | |
|---|---|---|
| 5 | 8 | 6 |
| + 1 | 3 | 6 |
| | | |

Write the irregular plural nouns.

| 1 ox |
|---|
| 3 _____ |

| 1 cactus |
|---|
| 2 _____ |

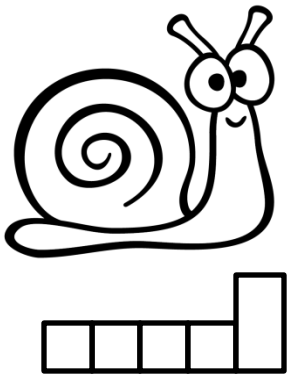

Spell the long a word in the word boxes.

Pick one of the homophones, then write a sentence about it.

pair pear

_____

_____

_____

_____

_____

Write a repeated addition sentences for the array.

o o o

o o o

o o o

_____ + _____ + _____ = _____

©Tobin, June 2013

Name: _____ _____

Date: _____ _____, _____

# Morning Work 120

Fill in the irregular past tense of the verb.

My brother will <u>break</u> my toy when he touches it.

My brother _____ my toy when he touched it.

Write four facts for the numbers.

| 18, 10, 8 |
|---|

_____ + _____ = _____

_____ + _____ = _____

_____ - _____ = _____

_____ - _____ = _____

Subtract the numbers.

| | | |
|---|---|---|
| | 8 | 2 |
| - | 2 | 7 |
| | | |

You need to put your toys away by yourself.

What is the reflexive pronoun in the sentence? _____

What is the subject it is referring to? _____

Choose the correct definition for the multiple meaning word.

I looked at my <u>watch</u> and it said 2:30.

- ○ watch (v)- to view something
- ○ watch (n)- an object you wear on your wrist that tells time

Draw the hands on the clock.

2:15

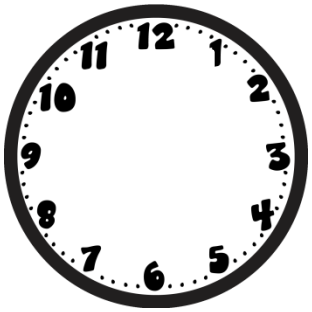


©Tobin, June 2013

Name: _____ _____

Date: _____ _____, _____

# Morning Work 121

Fix the sentence.

i hav monee. it iz a quarter nickel and dim

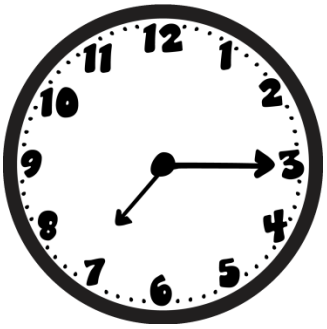

What time is it?

_____:_____

Spell three words with the /ai/ vowel team.

_____

_____

_____

Round each number to the nearest ten.

15 _____

39 _____

68 _____

41 _____

Circle the correct homonym that belongs in this sentence.

My uncle's _____ is my cousin.

sun son

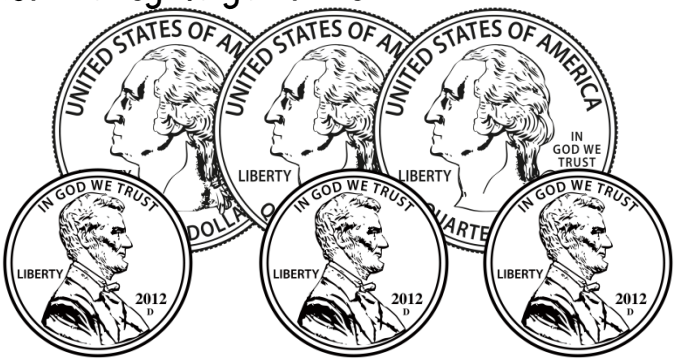

How much money do you have?

_____ ¢

©Tobin, June 2013

Name: _____ _____

Date: _____ _____, _____

# Morning Work 122

Solve the math problems.

| | | | | |
|---|---|---|---|---|
| 75 | 89 | 33 | 54 | 24 |
| + 10 | + 10 | +50 | +30 | +60 |

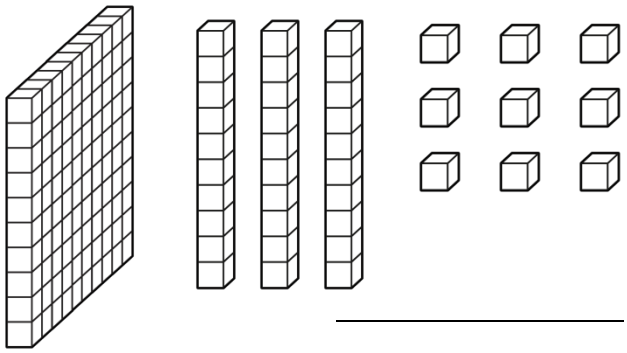

How many block are there?

_____

struggle (v)- to try very hard at something, sometimes failing

Use struggle in a sentence.

_____

_____

_____

Make these nouns plural. Remember the –f/-ves rule.

1 calf- 3 _____

1 shelf- 3 _____

1 wolf- 4 _____

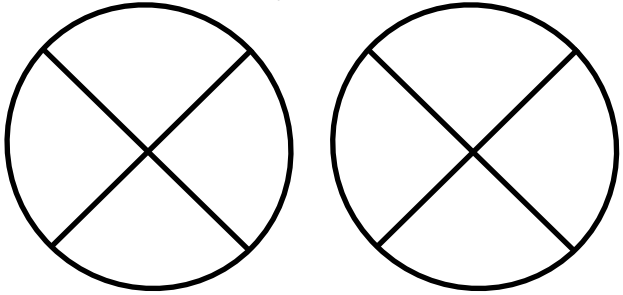

Show 2 different ways to show 1 out of 4.

Pick one of the homophones, then write a sentence about it.

aunt ant

_____

_____

_____

_____

©Tobin, June 2013

Name: _____ _____

Date: _____ _____, _____

Morning Work 123

# Beth the Butterfly

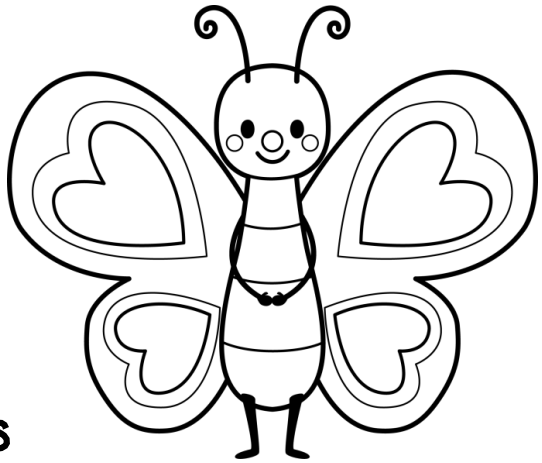

There was a butterfly named Beth who liked to fly around. Her favorite thing to do was fly from Windy Street to Rocky Drive. While she flew between these roads, she always saw her friends. Some of her friends were Farley the Frog, Timmy the Turtle, and Buzzy the Bee. Beth the Butterfly always made sure to land on a child's nose to make sure they smiled for the day.

Why does Beth land on a child's nose everyday?

_____

_____

Name two of Beth's friends?

_____

_____

Who was the main character of the story?

- ◯ A. Beth the Butterfly
- ◯ B. Farley the Frog
- ◯ C. Timmy the Turtle
- ◯ D. Buzzy the Bee

©Tobin, June 2013

Name: _____ _____

Date: _____ _____, _____

# Morning Work 124

Write the expanded form.

880

_____ + _____ + _____ = _____

Write the abbreviation next to each word.

March _____

Doctor _____

December _____

Saturday _____

Show the possessive form using an apostrophe.

Evelyn_____ homework

Ethan_____ backpack

Emily_____ lunch

Write four facts using the numbers.

| 17, 8, 9 |
|---|

_____ + _____ = _____

_____ + _____ = _____

_____ - _____ = _____

_____ - _____ = _____

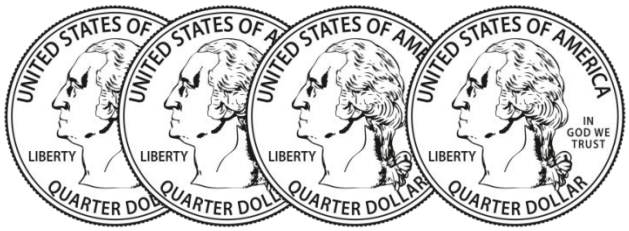

How much money do you have?

_____ ¢

symbol (n)- a word or thing that stands for something else

Use symbol in a sentence.

_____

_____

_____

©Tobin, June 2013

Name: _____ _____

Date: _____ _____, _____

# Morning Work 125

Write two sentences about what super power you would like to have.

_____

_____

_____

_____

Fill in the missing hundreds.

100, _____, _____, 400,

_____, 600, _____, _____,

_____, 1,000

Round each number to the nearest ten.

56 _____

97 _____

14 _____

92 _____

Fill in the missing quotation marks.

My brother yelled, I can't see anything!

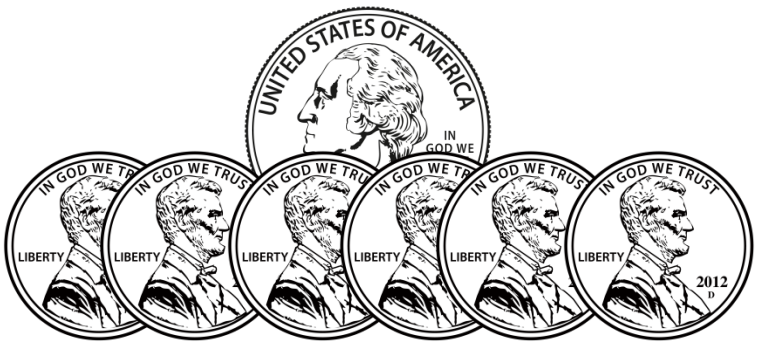

How much money do you have?

_____ ¢

©Tobin, June 2013

Name: _____ _____

Date: _____ _____, _____

# Morning Work 126

Circle the two sentences where the multiple meaning word means the same thing.

Please check your paper for mistakes.

My mom wrote a check for $100.

Did you check to see if you turned out the lights?

The kids down the street rode their bikes by themselves.

What is the reflexive pronoun in the sentence? _____

What is the subject it is referring to? _____

Circle the adverb in each sentence.

The fire truck blew its siren loudly.

The baby walked slowly.

The dogs ran quickly around the yard.

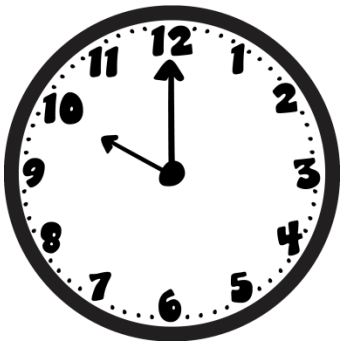

What time is it?

_____ : _____

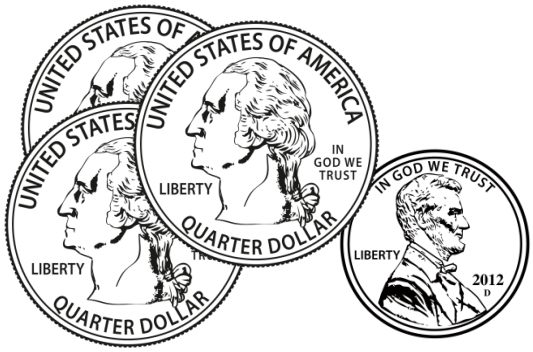

How much money do you have?

_____ ¢

©Tobin, June 2013

Name: _____ _____

Date: _____ _____, _____

# Morning Work 127

Write the missing numbers.

| | | | | | |
|---|---|---|---|---|---|
| 24 | ____ | ____ | ____ | ____ | 29 |
| 57 | ____ | ____ | ____ | ____ | 62 |
| 41 | ____ | ____ | ____ | ____ | 46 |
| 20 | ____ | ____ | ____ | ____ | 25 |
| 68 | ____ | ____ | ____ | ____ | 73 |

Write rhyming words next to the given words.

| | |
|---|---|
| drink | |
| pure | |
| fine | |

Add the math problem.

| | | | |
|---|---|---|---|
| | 4 | 3 | 5 |
| + | 1 | 3 | 7 |
| | | | |

Circle the correct homophone that belongs in this sentence.

My teacher told me to _____ a sentence.

write right

Write the contractions.

would have

_____

would not

_____

Complete the part-part-whole mat. Show your work.

| | |
|---|---|
| 24 | |
| | 11 |

_____

©Tobin, June 2013

Name: _____ _____

Date: _____ _____, _____

# Morning Work 128

Fix the sentences.

mi mom an dad cuk breakfast. i ate eggs bacon and pancakes

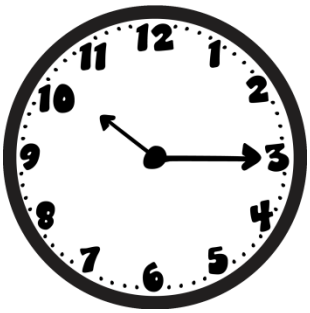

What time is it?

_____:_____

Round each number to the nearest ten.

87 _____

54 _____

36 _____

22 _____

Write five nouns you may find in a forest.

_____

_____

_____

_____

_____

Write the contractions.

did not

_____

do not

_____

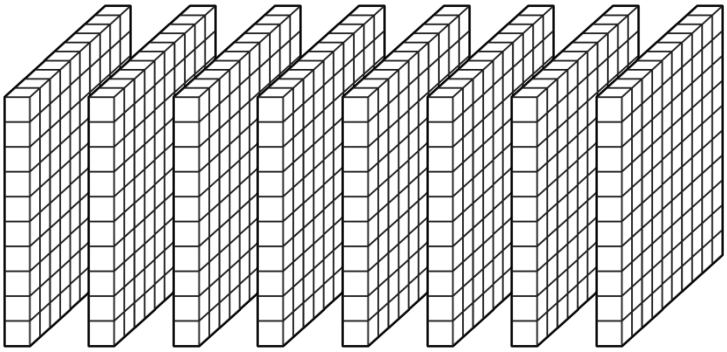

How many blocks are there?

_____

©Tobin, June 2013

Name: _____ _____

Date: _____ _____, _____

# Morning Work 129

Circle the two sentences where the multiple meaning word means the same thing.

Did you see the stop sign?

Did you sign your name?

The sign said 'Do not enter'.

Put the words in ABC order.

| | | |
|---|---|---|
| slick | street | sink |
| stop | smudge | sleep |

| |
|---|
| 1. |
| 2. |
| 3. |
| 4. |
| 5. |
| 6. |

Add the numbers.

| | | |
|---|---|---|
| | 6 | 8 |
| + | 1 | 8 |
| | | |

Draw the hands on the clock.

5:45

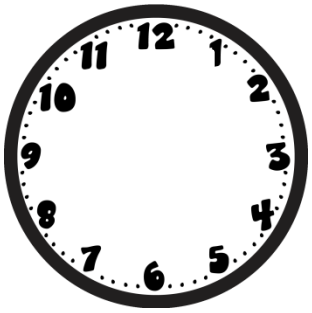


Write the numbers that are <u>100 less</u> than the number given.

| | |
|---|---|
| 645 | |
| 889 | |
| 657 | |
| 275 | |

Circle a.m. or p.m. to tell what time of the day you would do these things.

| doing your homework | |
|---|---|
| a.m. | p.m. |

| eating breakfast | |
|---|---|
| a.m. | p.m. |

| going to sleep | |
|---|---|
| a.m. | p.m. |

©Tobin, June 2013

Name: _____ _____

Date: _____ _____, _____

# Morning Work 130

Write < or >.

thirty-five ____ forty-seven

fifty-two ____ fifty-five

seventy-one ____ sixty-one

eighty-nine _____ eighty-eight

thirty-three ____ forty-three

Fill in the missing quotation marks.

Dawn asked, Do you know where she keeps her phone?

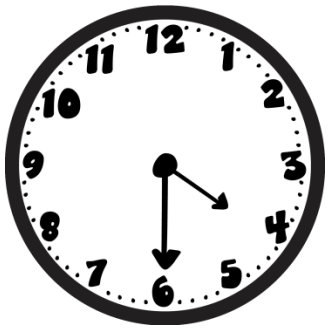

What time is it?

_____:_____

Write a rhyming word next to the given word.

| | |
|---|---|
| dress | |
| song | |
| later | |

Spell three words with the /oa/ vowel team.

_____

_____

_____

Write a repeated addition sentences for the array.

o o o o o o

o o o o o o

o o o o o o

_____ + _____ + _____ = _____

©Tobin, June 2013

Name: _____ _____

Date: _____ _____, _____

# Morning Work 131

Write two sentences about what school subject is your favorite.

_____

_____

_____

_____

Write the abbreviation next to each street name .

street _____

road _____

lane _____

drive _____

Circle a.m. or p.m. for what time of the day you would do these things.

| waking up | |
|---|---|
| a.m. | p.m. |

| eating dinner | |
|---|---|
| a.m. | p.m. |

| getting off the bus after school | |
|---|---|
| a.m. | p.m. |

Write four facts using the numbers.

8, 6, 14

_____ + _____ = _____

_____ + _____ = _____

_____ - _____ = _____

_____ - _____ = _____

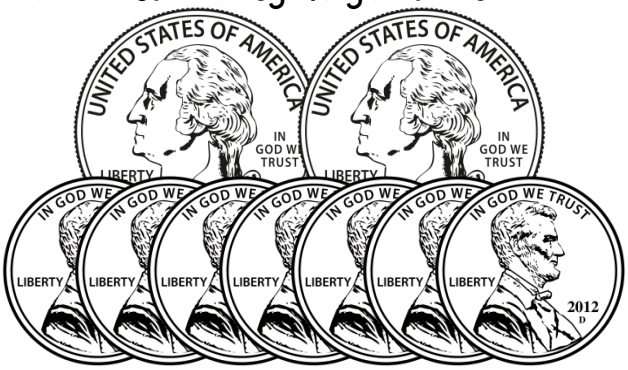

How much money do you have?

_____ ¢

©Tobin, June 2013

Name: _____ _____

Date: _____ _____, _____

Morning Work 132

# St. Patrick's Day

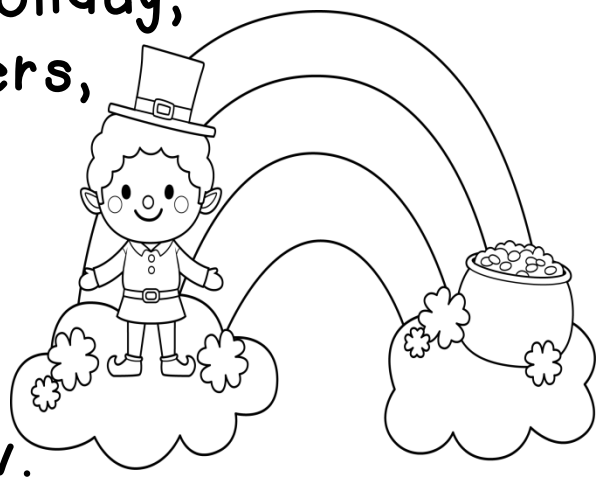

St. Patrick's Day is an Irish holiday celebrated on March 17th. This holiday is a yearly celebration to honor the patron Saint Patrick. On this day, people wear green and eat Irish foods. There are a few symbols for this holiday, such as four leaf clovers, leprechauns, and pots of gold. A leprechaun is a small Irish fairy, who likes to find gold at the end of a rainbow.

When is St. Patrick's Day?

_____

What are two symbols for the holiday?

_____

_____

_____

Who does this holiday honor?

- ◯ A. Santa Claus
- ◯ B. Leprechauns
- ◯ C. Patron Saint Patrick
- ◯ D. Irish clovers

©Tobin, June 2013

Name: _____ _____

Date: _____ _____, _____

# Morning Work 133

Answer the questions using the graph.

Snowy Days

| Months | |
|---|---|
| December | ❄ |
| January | ❄ ❄ ❄ ❄ |
| February | ❄ ❄ ❄ ❄ ❄ ❄ ❄ ❄ |

❄ = 2 days

How many days did it snow in December? _____

How many days did it snow in February? _____

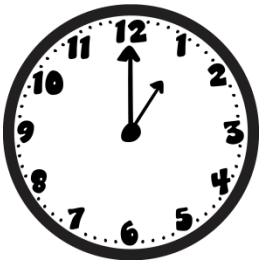

What time is it?

_____:_____

Circle the correct homophone that belongs in this sentence.

My mom had _____ different aprons.

ate eight

Add the numbers.

| | | |
|---|---|---|
| | ☐ | ☐ |
| | 6 | 5 |
| + | 2 | 5 |
| | | |

Circle the adverb in each sentence.

I watched the race excitedly.

The girls giggled loudly.

The squirel scurried quickly.

Add the suffix –ful to each word, then put the word into the correct sentence.

| | | |
|---|---|---|
| peace___ | truth___ | respect___ |

The park was very _____ and quiet.

He was _____ when we asked if he was lying.

She is polite and _____.

©Tobin, June 2013

Name: _____ _____

Date: _____ _____, _____

# Morning Work 134

Fill in the irregular past tense verb.

I will <u>draw</u> my mom a picture for Mother's Day.

I _____ my mom a picture for Mother's Day.

afraid (adj)- feeling scared or nervous about something that will happen

Use the word <u>afraid</u> in a sentence.

_____

_____

_____

Add the math problem.

| | | |
|---|---|---|
| 3 | 9 | 1 |
| + 1 | 5 | 4 |
| | | |

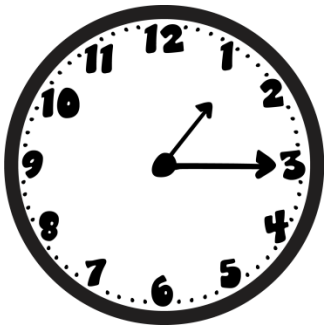

What time is it?

_____:_____

Write the expanded form.

887

_____ + _____ + _____ = _____

He hurt himself when he stepped on a rusty nail on the dock.

What is the reflexive pronoun in the sentence? _____

What is the subject it is referring to? _____

©Tobin, June 2013

Name: _____ _____

Date: _____ _____, _____

# Morning Work 135

Add the suffix –able onto each word, then fill the word into the correct sentence.

| chew___ | bend___ |
|---|---|

My toy is _____ because I can mold the arms and legs all around without them breaking.

My vitamins are _____ so I don't have to swallow them.

Fill in the irregular past tense verb.

I will <u>drive</u> to the beach.

I _____ to the beach.

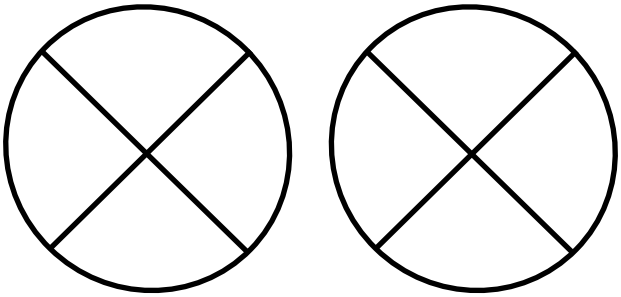

Color 2 out of the 4 parts.

Solve the math problems.

| | | | | |
|---|---|---|---|---|
| 80 | 90 | 70 | 50 | 90 |
| -30 | -50 | -30 | -40 | -30 |

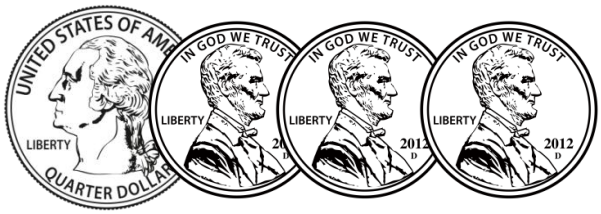

How much money do you have?

_____¢

Fill in the missing quotation marks,

My mom asked, Will you pick me up from the store?

©Tobin, June 2013

©Tobin, Nov. 2014

# Like this?
# Check these out...

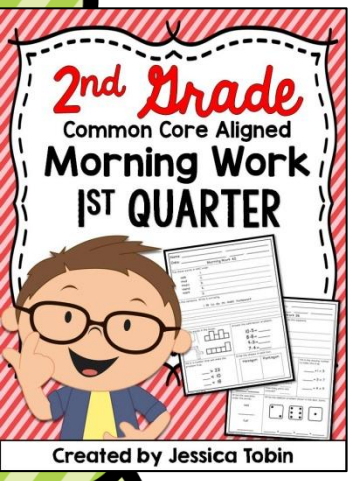


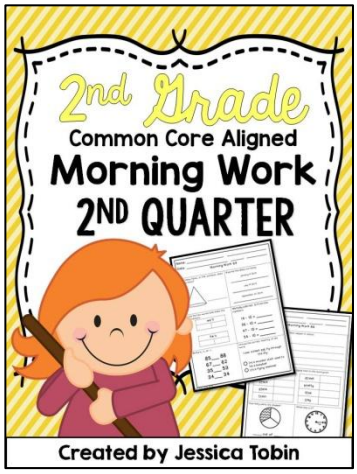


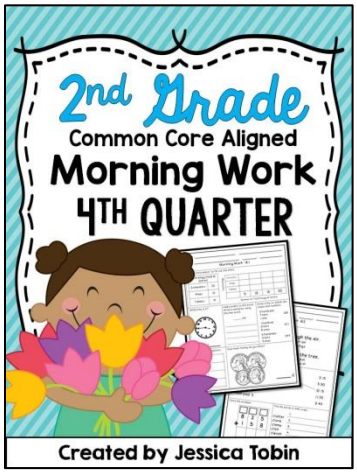


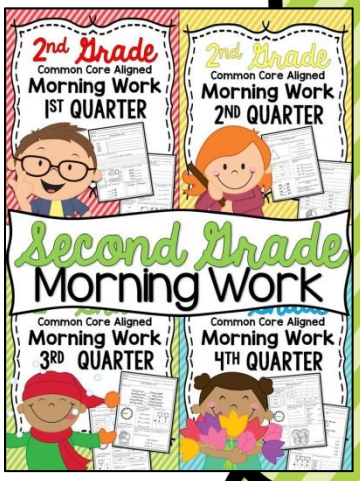


**2nd Grade Morning Work**

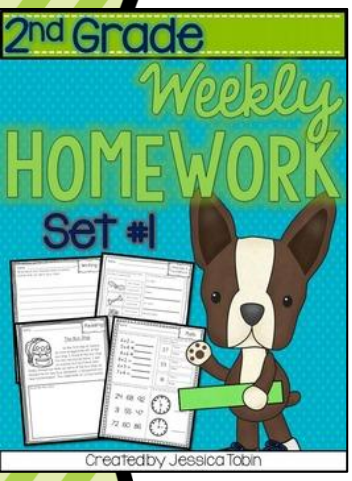


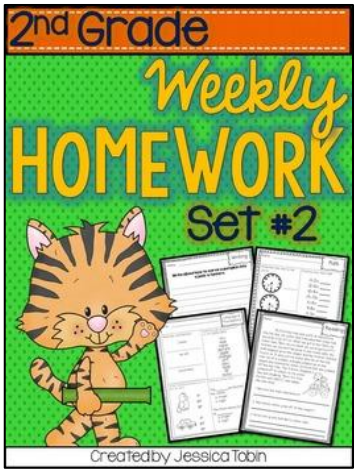


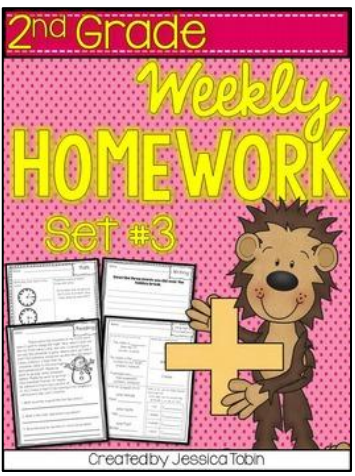


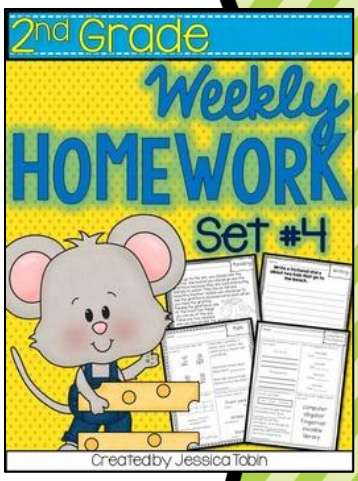


**2nd Grade Homework**

# Thank you
## for your download.

©Tobin, Nov. 2014

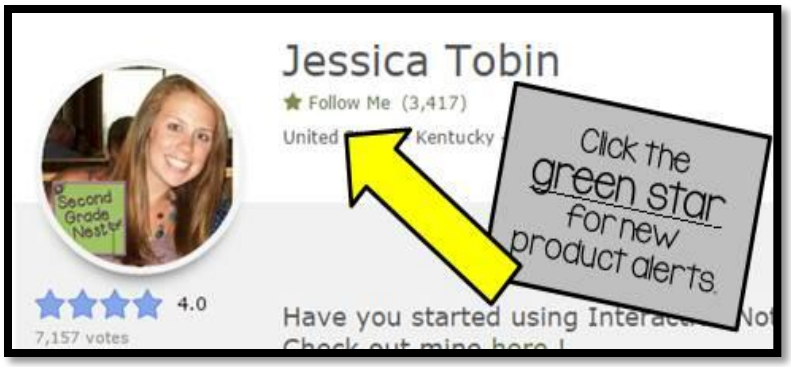


How to keep updated with freebies, new products, and giveaways!

I'd love your feedback!

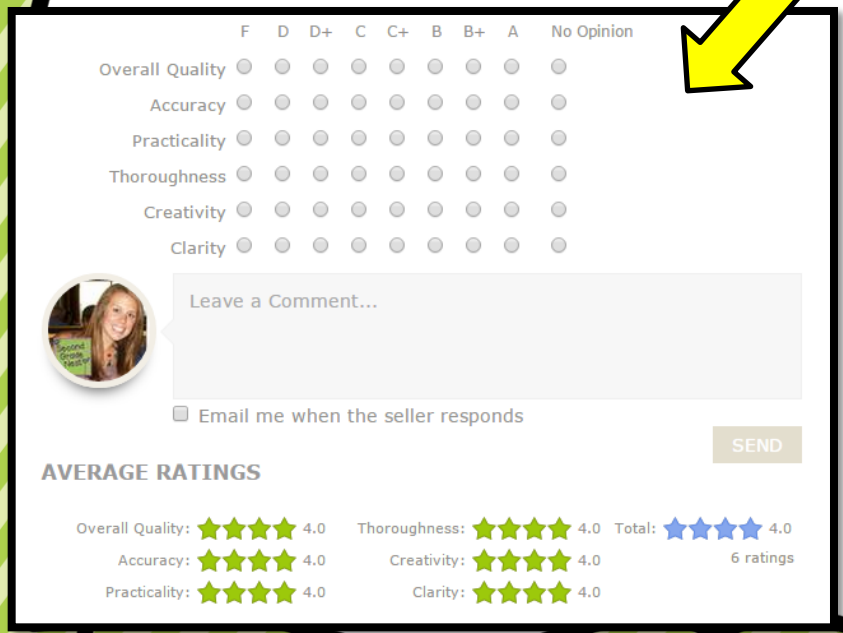


Graphics Used

GRAPHICS FROM the POND

Ashley Hughes

ZIP-A-DEE DOO-DAH Designs

ink Cat studio

http://www.teacherspayteachers.com/Store/Zip-a-dee-doo-dah-Designs